Class Name : **Lacoste College Algebra Fall 2019**

Student Name : _____

Instructor Name : **Master Templates**

Instructor Note : **All practice problems for Exam 3. There are multiple versions so that you can try challenging problems more than once.**

Question 1

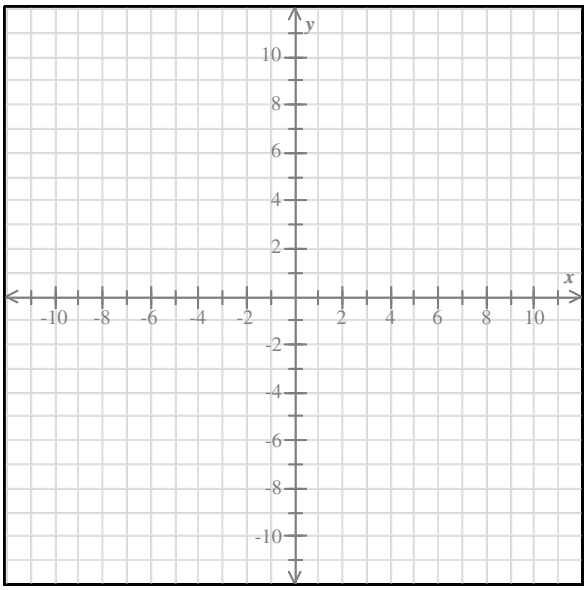

Graph the equation.

$$y = -5\left|x\right|$$

of 58

© 2019 McGraw-Hill Education. All Rights Reserved.

Question 2

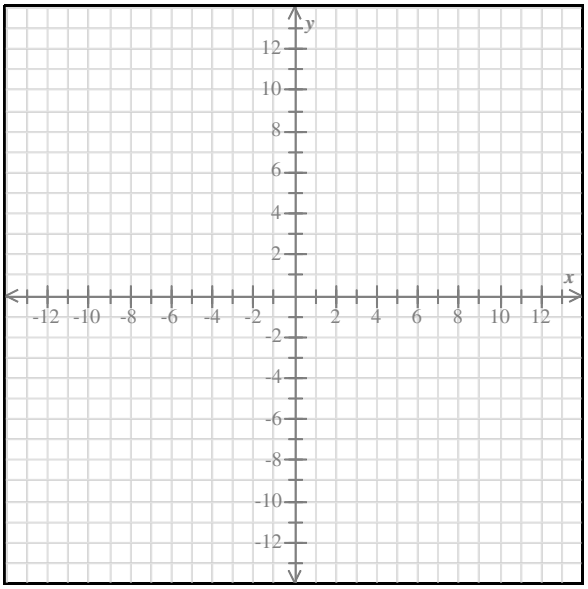

Graph the parabola.

$$y = -3x^2$$

of 58

Question 3

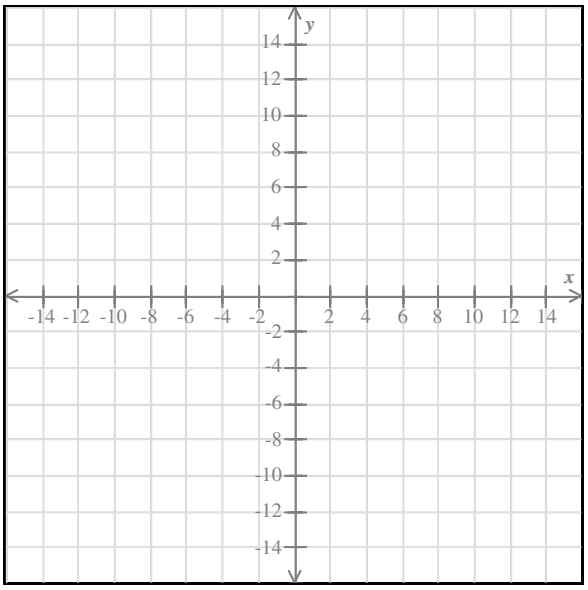

of 58

Graph

$$y = \frac{1}{2}x^3.$$

© 2019 McGraw-Hill Education. All Rights Reserved.

Question 4 of 58

The function f is defined as follows.

$$f(x) = \sqrt[3]{x} + 1$$

Find $f(27)$ and $f(-125)$.

$$f(27) = \square$$

$$f(-125) = \square$$

Question 5

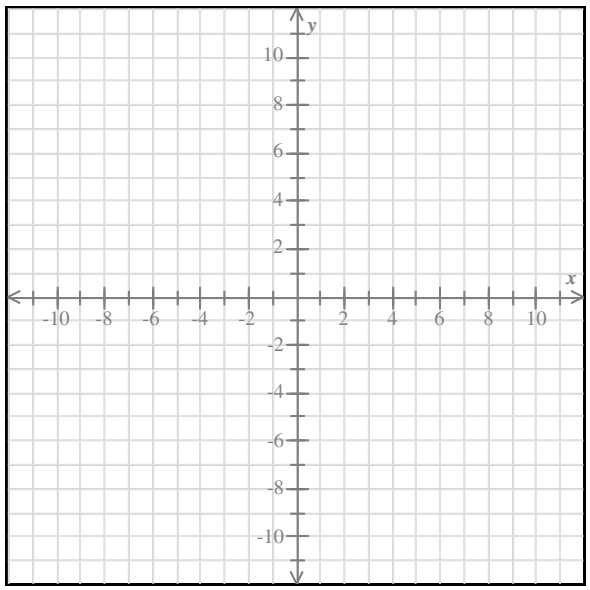

Graph the equation.

$$y = 4|x+4| - 5$$

of 58

© 2019 McGraw-Hill Education. All Rights Reserved.

Question 6

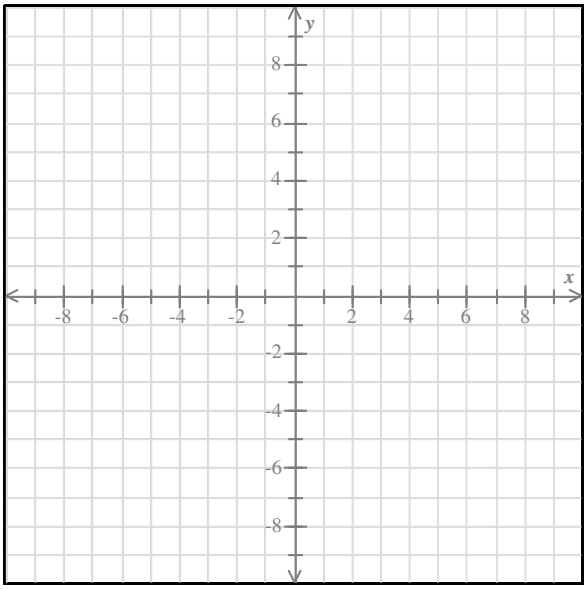

Graph the parabola.

$$y = (x-4)^2 + 2$$

of 58

Question 7

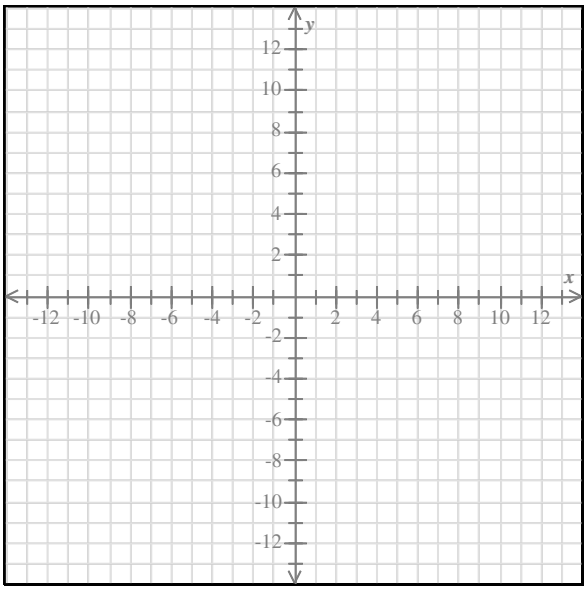

Graph the function $f(x) = \sqrt{x} - 5$.

of 58

© 2019 McGraw-Hill Education. All Rights Reserved.

Question 8

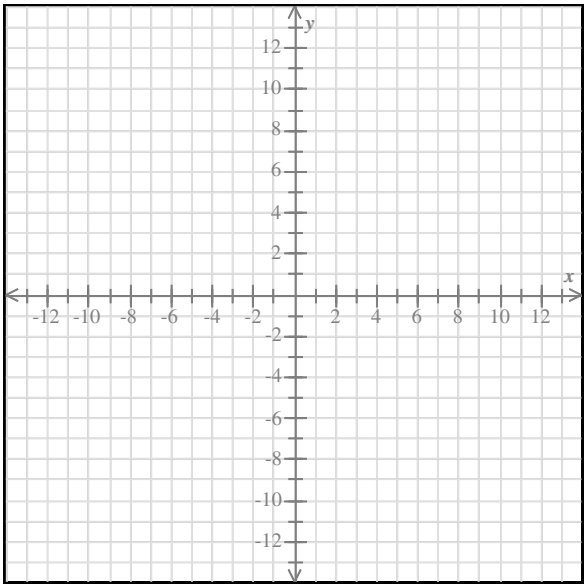

Graph the function $f(x) = \sqrt{x-4} - 3$.

of 58

Question 9

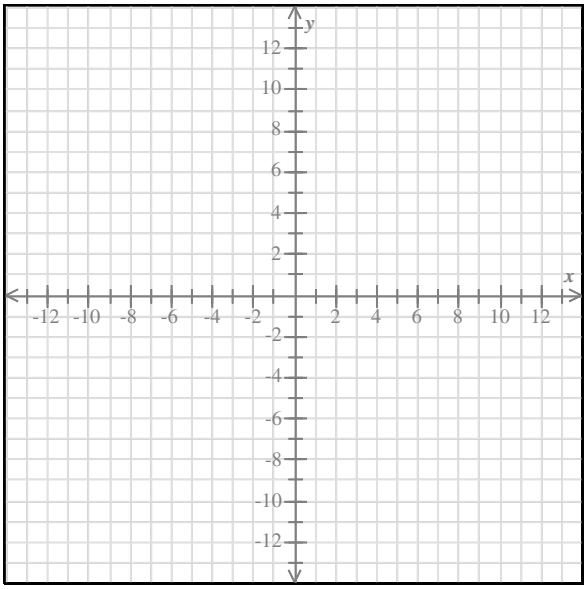

Graph the following function.

$$f(x) = \sqrt[3]{x+5}$$

of 58

© 2019 McGraw-Hill Education. All Rights Reserved.

Question 10 of 58

For each graph, choose the function that best describes it.

(a)

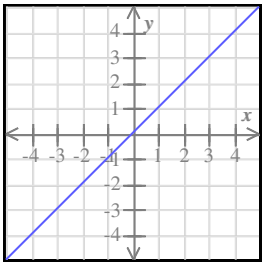

- $f(x)=1$
- $f(x)=x$
- $f(x)=x^2$
- $f(x)=x^3$
- $f(x)=\sqrt{x}$
- $f(x)=|x|$
- $f(x)=\frac{1}{x}$
- $f(x)=\frac{1}{x^2}$

(b)

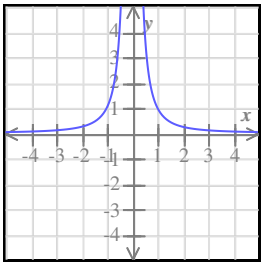

- $f(x)=1$
- $f(x)=x$
- $f(x)=x^2$
- $f(x)=x^3$
- $f(x)=\sqrt{x}$
- $f(x)=|x|$
- $f(x)=\frac{1}{x}$
- $f(x)=\frac{1}{x^2}$

(c)

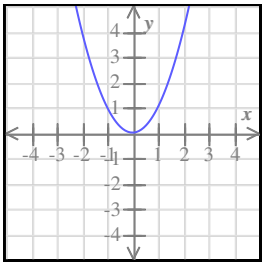

- $f(x)=1$
- $f(x)=x$
- $f(x)=x^2$
- $f(x)=x^3$
- $f(x)=\sqrt{x}$
- $f(x)=|x|$
- $f(x)=\frac{1}{x}$
- $f(x)=\frac{1}{x^2}$

(d)

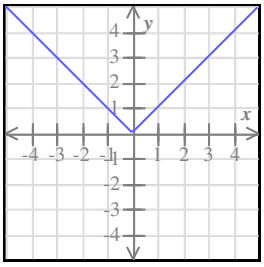

- $f(x)=1$
- $f(x)=x$
- $f(x)=x^2$
- $f(x)=x^3$
- $f(x)=\sqrt{x}$
- $f(x)=|x|$
- $f(x)=\frac{1}{x}$
- $f(x)=\frac{1}{x^2}$

© 2019 McGraw-Hill Education. All Rights Reserved.

Question 11

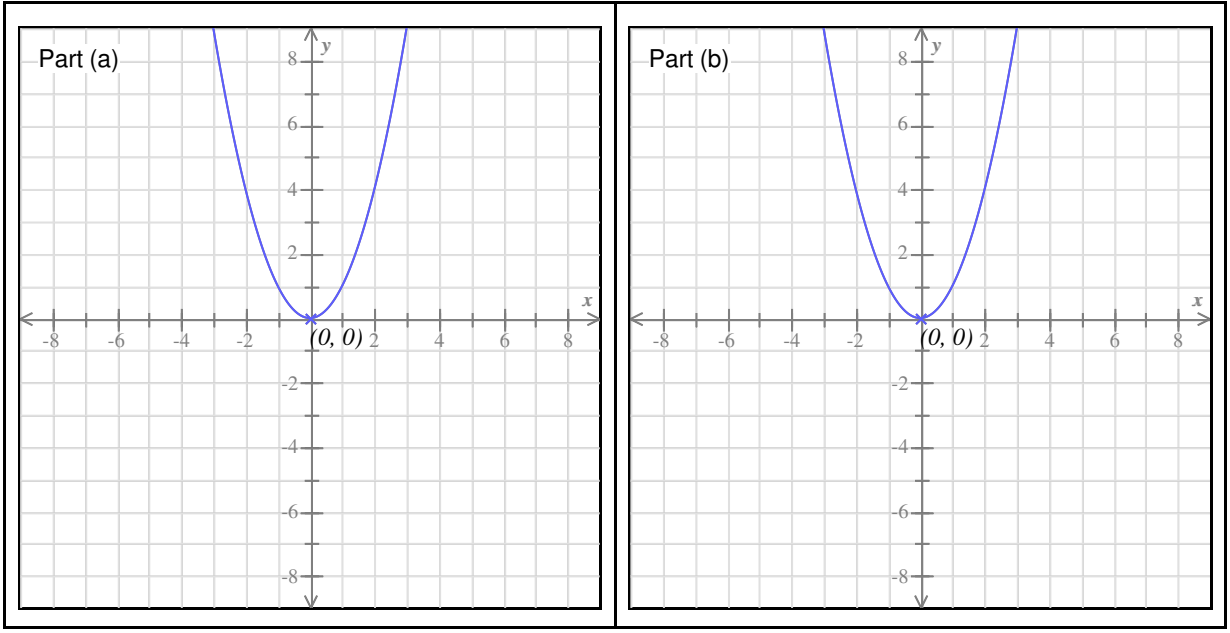

of 58

Translate each graph as specified below.

(a) The graph of $y = x^2$ is shown. Translate it to get the graph of $y = x^2 - 1$.

(b) The graph of $y = x^2$ is shown. Translate it to get the graph of $y = (x - 4)^2$.

Question 12

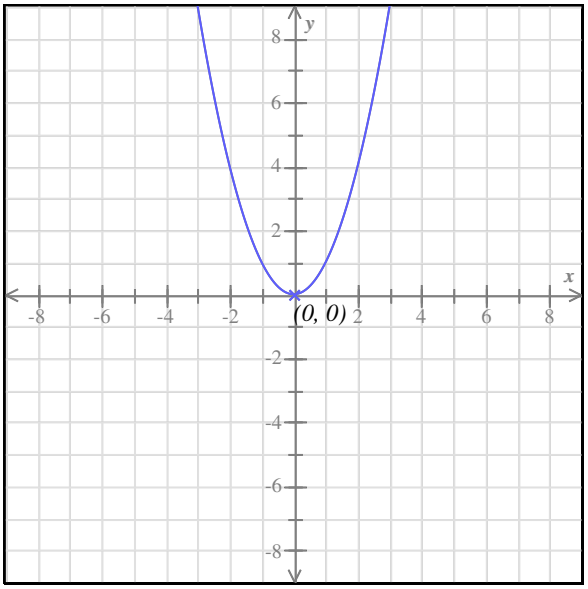

of 58

Below is the graph of $y = x^2$.

Translate it to make it the graph of $y = (x + 4)^2 - 2$.

© 2019 McGraw-Hill Education. All Rights Reserved.

Question 13

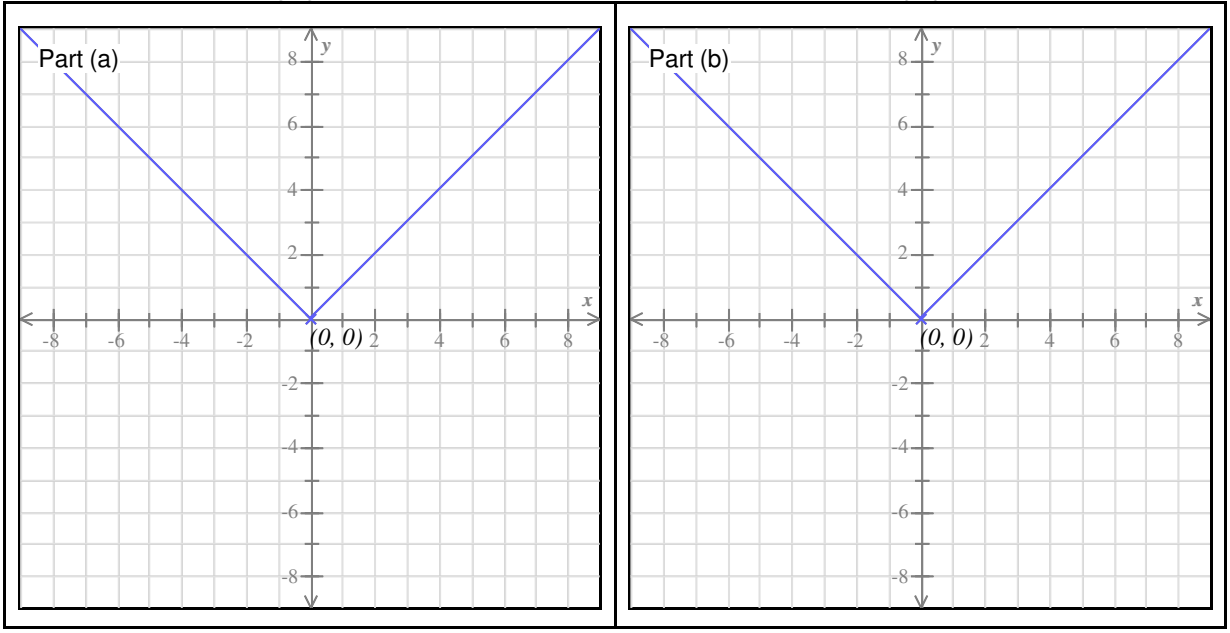

of 58

Translate each graph as specified below.

(a) The graph of $y = |x|$ is shown. Translate it to get the graph of $y = |x+2|$.

(b) The graph of $y = |x|$ is shown. Translate it to get the graph of $y = |x| - 4$.

Question 14

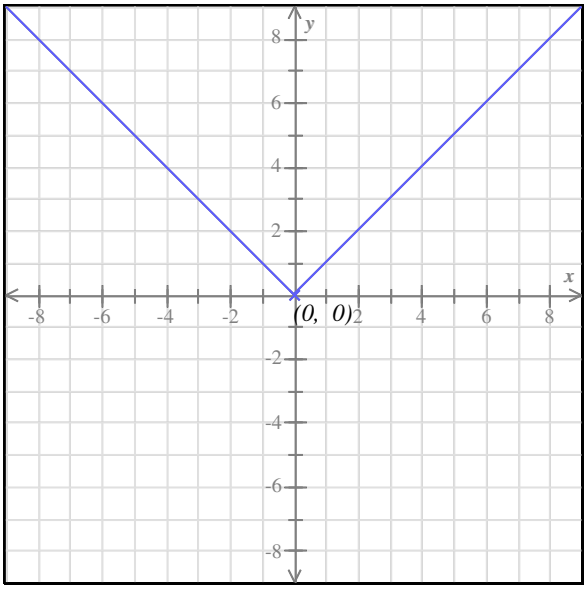

of 58

Below is the graph of $y = |x|$.

Translate it to make it the graph of $y = |x+3| + 2$.

© 2019 McGraw-Hill Education. All Rights Reserved.

Question 15 of 58

Look at the graphs and their equations below. Then fill in the information about the coefficients A, B, C, and D.

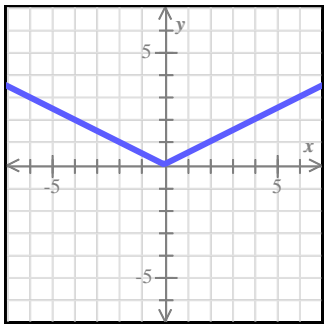

$y = A\,|x|$

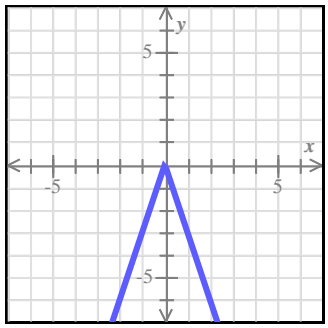

$y = B\,|x|$

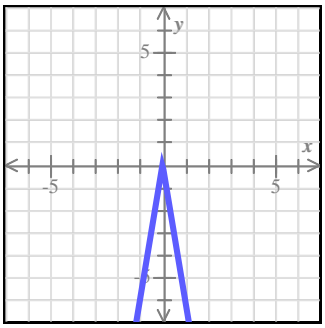

$y = C\,|x|$

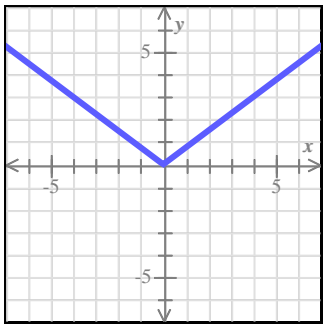

$y = D\,|x|$

	A	***B***	***C***	***D***
(a) For each coefficient, choose whether it is positive or negative	- Positive - Negative	- Positive - Negative	- Positive - Negative	- Positive - Negative
(b) Choose the coefficient closest to 0	○	○	○	○
(c) Choose the coefficient with the greatest value	○	○	○	○

Question 16 of 58

If the graph of the function g defined by

$$g(x) = 2x^2 - 4$$

is translated vertically downward by 3 units, it becomes the graph of a function f.

Find the expression for $f(x)$.

© 2019 McGraw-Hill Education. All Rights Reserved.

Question 17 of 58

Translate each graph as specified below.

(a)

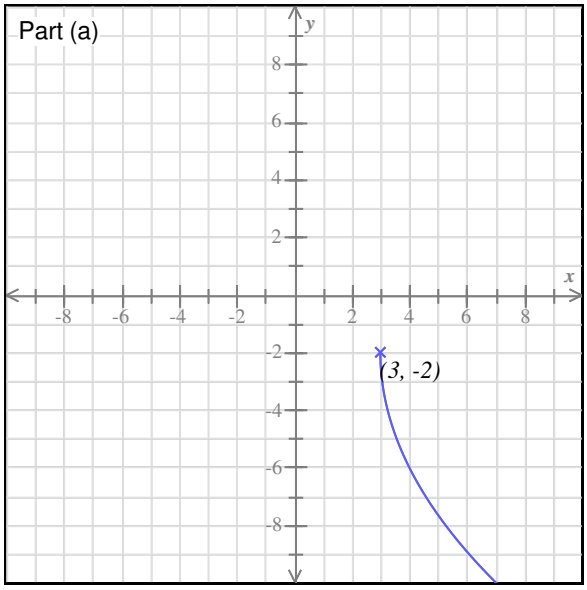

The graph of $y = f(x)$ is shown. Translate it to get the graph of $y = f(x) - 4$.
(b)

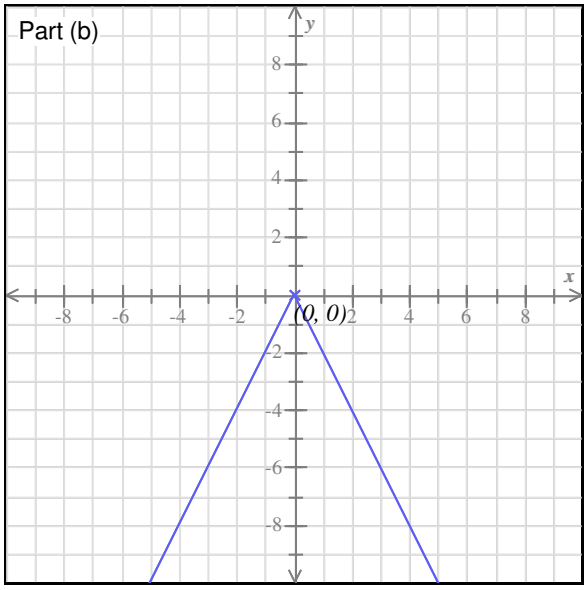

The graph of $y = g(x)$ is shown. Translate it to get the graph of $y = g(x + 2)$.

Question 18

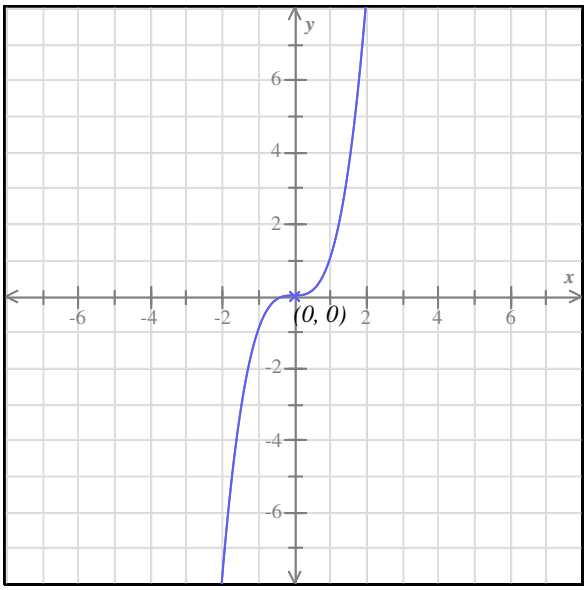

of 58

Below is the graph of $y = x^3$.

Translate it to make it the graph of $y = (x - 1)^3 - 3$.

© 2019 McGraw-Hill Education. All Rights Reserved.

Question 19 of 58

Transform each graph as specified below.

The graph of $y = f(x)$ is shown. Graph $y = \frac{1}{2}f(x)$.

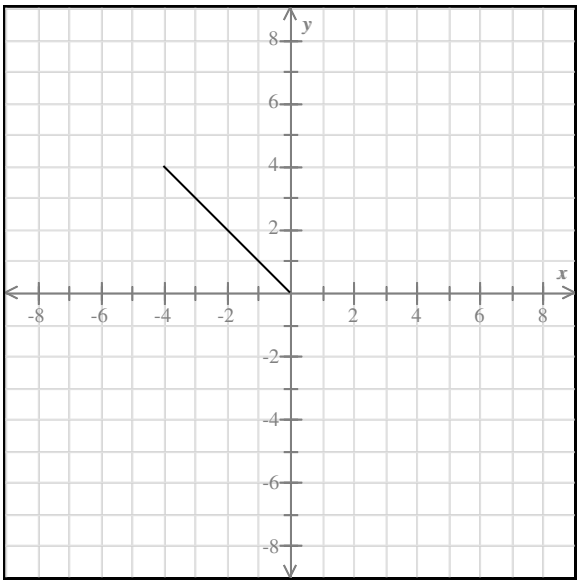

The graph of $y = g(x)$ is shown. Graph $y = g\left(\frac{1}{2}x\right)$.

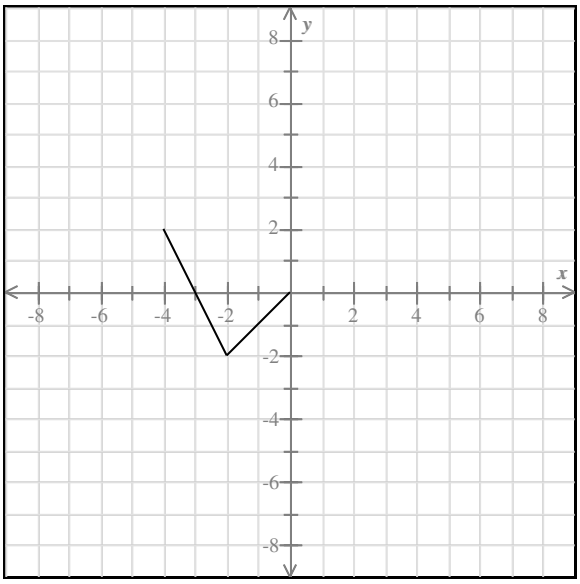

© 2019 McGraw-Hill Education. All Rights Reserved.

Question 20 of 58

Complete the following.

The graph of $y = h(x)$ is shown. Draw the graph of $y = h(2x) + 1$.

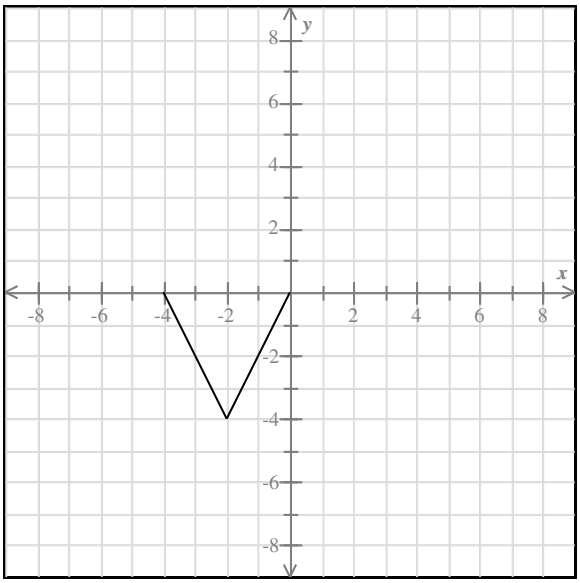

The graph of $y = g(x)$ is shown. Draw the graph of $y = -g(x) - 3$.

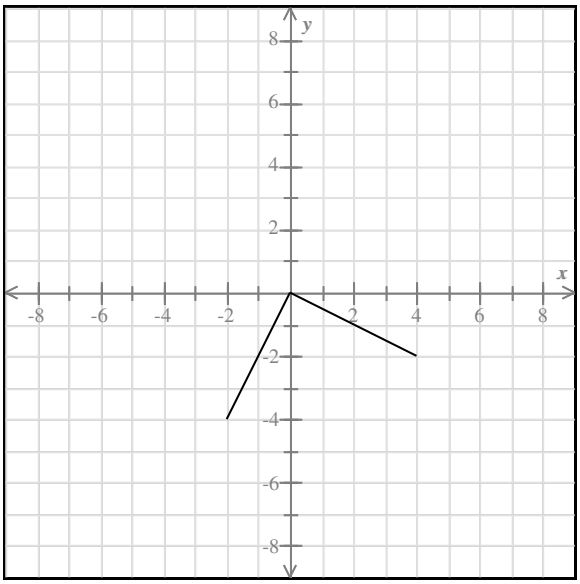

© 2019 McGraw-Hill Education. All Rights Reserved.

Question 21

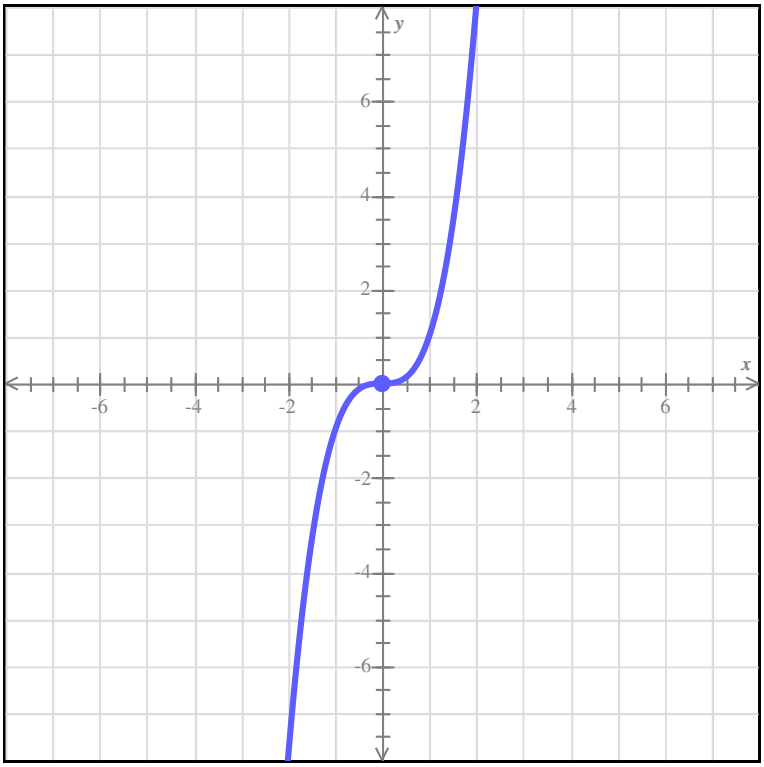

of 58

Below is the graph of $y = x^3$.

Transform it to make it the graph of $y = 2(x-4)^3 + 3$.

Question 22

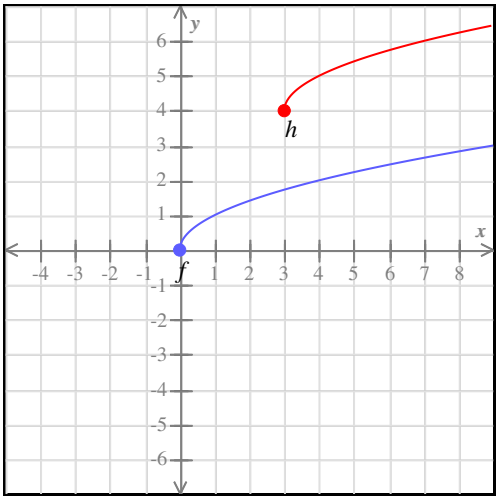

of 58

The graph of f (in blue) is translated a whole number of units horizontally and vertically to obtain the graph of h (in red).

The function f is defined by $f(x) = \sqrt{x}$.
Write down the expression for $h(x)$.

© 2019 McGraw-Hill Education. All Rights Reserved.

Question 23 of 58

For each graph, select *all* symmetries that apply.

(a)

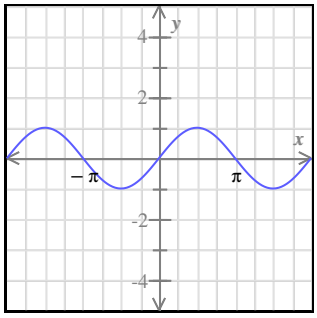

Symmetry:

- ☐ x-axis
- ☐ y-axis
- ☐ origin
- ☐ none of these

(b)

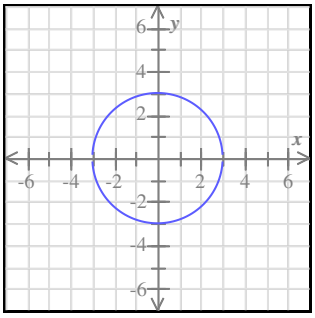

Symmetry:

- ☐ x-axis
- ☐ y-axis
- ☐ origin
- ☐ none of these

(c)

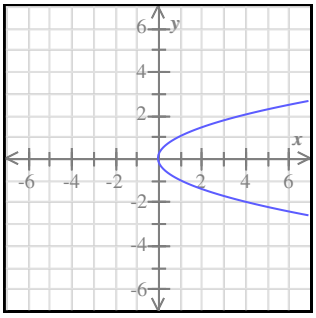

Symmetry:

- ☐ x-axis
- ☐ y-axis
- ☐ origin
- ☐ none of these

Question 24 of 58

For each equation, determine whether its graph is symmetric with respect to the x-axis, the y-axis, and the origin.

Check *all* symmetries that apply.

$$y = 1 - x^4$$

Symmetry:

☐ x-axis ☐ y-axis ☐ origin

☐ none of the above

$$25x^4 + 6y^4 = 90$$

Symmetry:

☐ x-axis ☐ y-axis ☐ origin

☐ none of the above

© 2019 McGraw-Hill Education. All Rights Reserved.

Question 25 of 58

Suppose that the function g is defined, for all real numbers, as follows.

$$g(x)=\begin{cases} -3 & \text{if } x \le -2 \\ (x+1)^2 & \text{if } -2 < x \le 1 \\ \frac{1}{2}x+2 & \text{if } x > 1 \end{cases}$$

Find $g(0)$, $g(1)$, and $g(2)$.

$g(0)$
$g(1)$
$g(2)$

Question 26

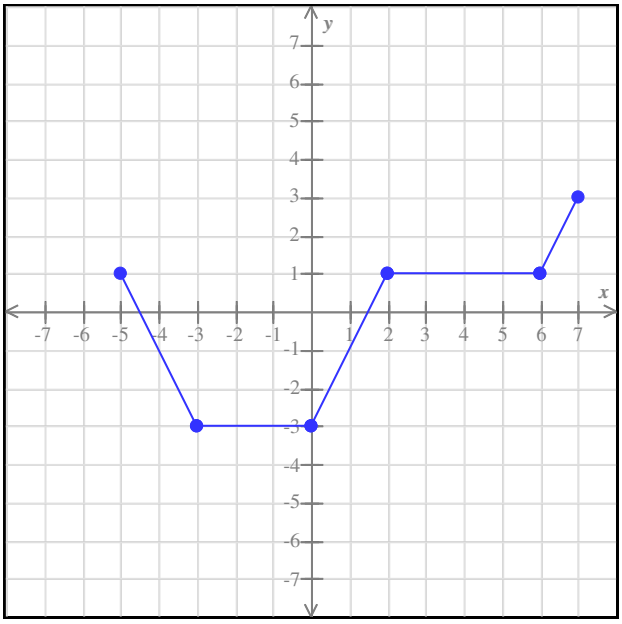

of 58

Determine the interval(s) on which the function is (strictly) increasing.

Write your answer as an interval or list of intervals.
When writing a list of intervals, make sure to separate each interval with a comma and to use as few intervals as possible.

Click on "None" if applicable.

© 2019 McGraw-Hill Education. All Rights Reserved.

Question 27

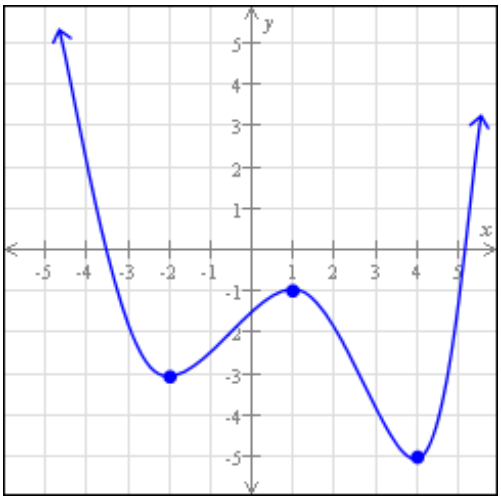

of 58

Here is a graph of the function f:

Use the graph to find the following.
If there is more than one answer, separate them with commas.

(a) All local minimum values of f:

(b) All values at which f has a local minimum:

Question 28

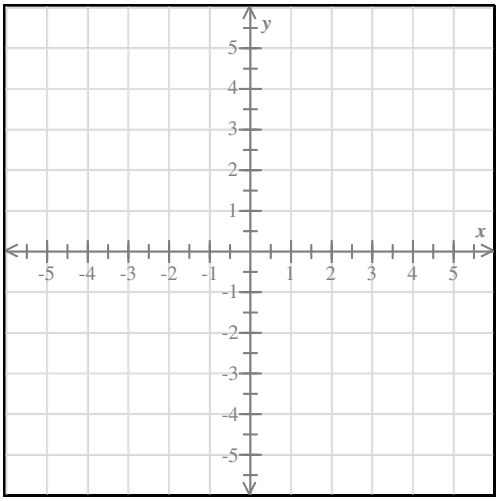

Graph the function f:

of 58

Suppose that the function f is defined, for all real numbers, as follows.

$$f(x) = \begin{cases} 1 & \text{if } x \leq -2 \\ x & \text{if } -2 < x < 2 \\ 1 & \text{if } x \geq 2 \end{cases}$$

© 2019 McGraw-Hill Education. All Rights Reserved.

Question 29

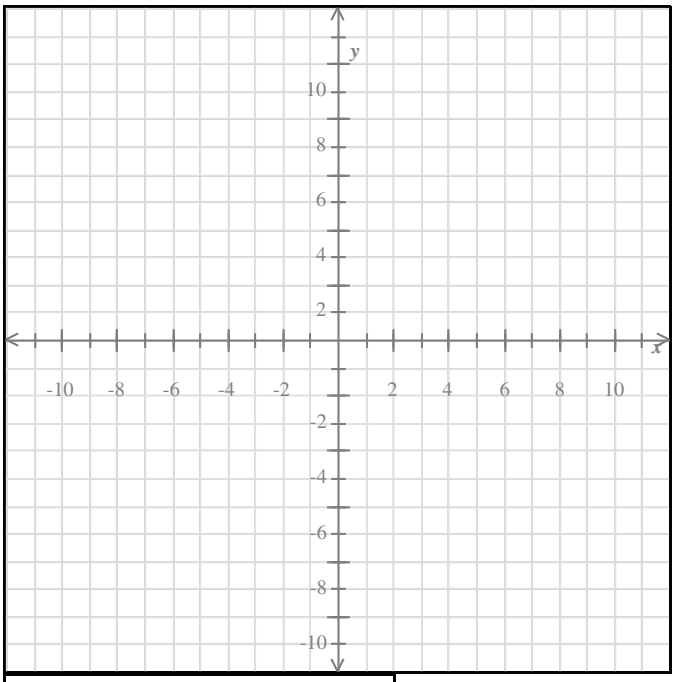

Graph the function f. Then determine whether or not the function is continuous.

of 58

Suppose that the function f is defined, for all real numbers, as follows.

$$f(x) = \begin{cases} x - 4 & \text{if } x < 2 \\ -2x + 2 & \text{if } x \geq 2 \end{cases}$$

Is the function continuous?

- Yes
- No

© 2019 McGraw-Hill Education. All Rights Reserved.

Question 30

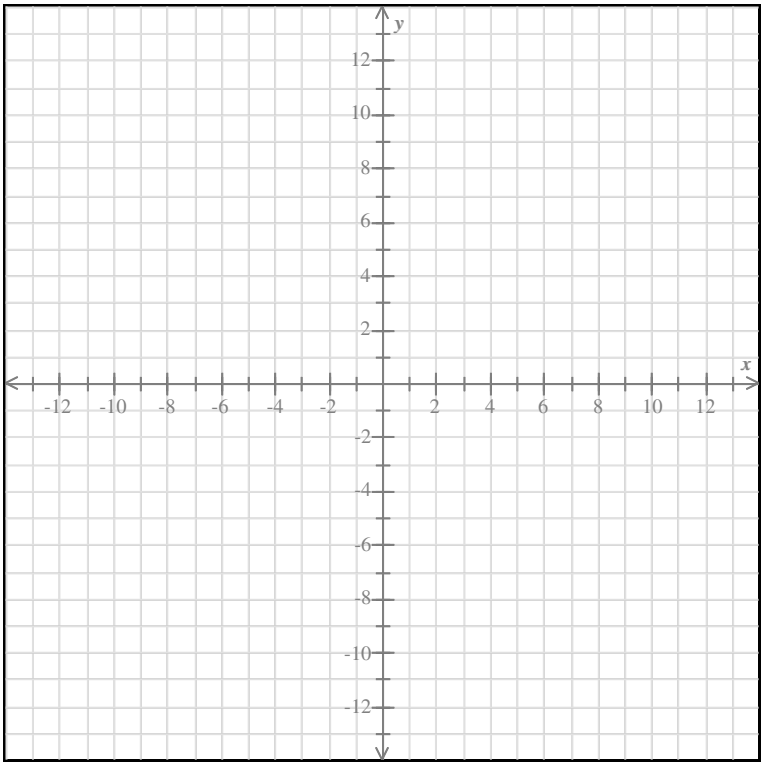

Graph the function f. Then determine whether or not the function is continuous.

of 58

Suppose that the function f is defined for all real numbers as follows.

$$f(x) = \begin{cases} 1 - x^2 & \text{if} \quad x < 1 \\ -2x - 3 & \text{if} \quad x \geq 1 \end{cases}$$

© 2019 McGraw-Hill Education. All Rights Reserved.

Question 31 of 58

Four functions are given below. Either the function is defined explicitly, or the entire graph of the function is shown.

For each, decide whether it is an even function, an odd function, or neither.

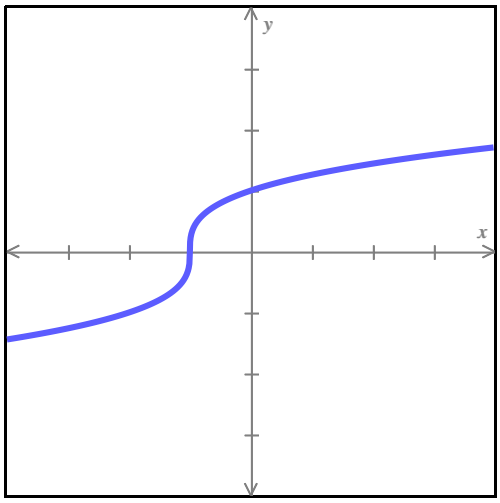

The function r

- Even - Odd - Neither

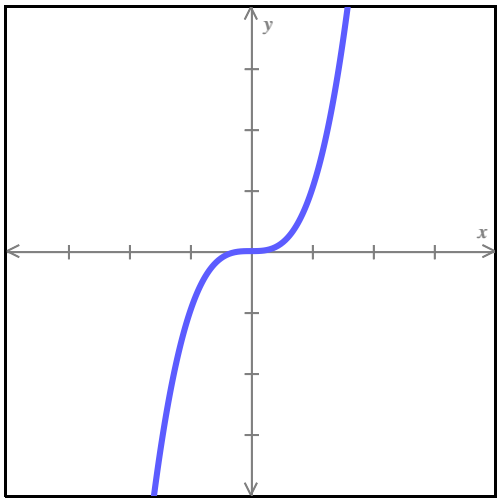

The function s

- Even - Odd - Neither

$g(x) = 5x^2$

- Even - Odd - Neither

$h(x) = -4x^5 + 3x^3$

- Even - Odd - Neither

© 2019 McGraw-Hill Education. All Rights Reserved.

Question 32 of 58

Three functions are given below.
For each, decide whether it is an even function, an odd function, or neither.

$f(x)=\sqrt{3x^2+1}$	$g(x)=x^2\lvert x\rvert+7$	$h(x)=\dfrac{1}{x+5}$
○ Even ○ Odd ○ Neither	○ Even ○ Odd ○ Neither	○ Even ○ Odd ○ Neither

Question 33 of 58

A car rental company's standard charge includes an initial fee plus an additional fee for each mile driven. The standard charge S (in dollars) is given by the function $S=14.95+0.60M$, where M is the number of miles driven.

The company also offers an option to insure the car against damage. The insurance charge I (in dollars) is given by the function $I=5.70+0.25M$.

Let C be the total charge (in dollars) for a rental that includes insurance. Write an equation relating C to M. Simplify your answer as much as possible.

Question 34 of 58

Suppose that the functions f and g are defined for all real numbers x as follows.

$$f(x)=x+5$$
$$g(x)=4x^2$$

Write the expressions for $(f+g)(x)$ and $(f\cdot g)(x)$ and evaluate $(f-g)(2)$.

$(f+g)(x)$
$(f\cdot g)(x)$
$(f-g)(2)$

© 2019 McGraw-Hill Education. All Rights Reserved.

Question 35 of 58

Suppose that the functions g and h are defined as follows.

$$g(x) = -2x^2 + 7$$
$$h(x) = 9x - 8$$

(a) Find $\left(\frac{g}{h}\right)(-4)$.

(b) Find all values that are NOT in the domain of $\frac{g}{h}$.

If there is more than one value, separate them with commas.

Question 36 of 58

Suppose that the functions f and g are defined as follows.

$$f(x) = \frac{x-5}{x+4} \qquad g(x) = \frac{x}{x+4}$$

Find $\frac{f}{g}$. Then, give its domain using an interval or union of intervals.

Simplify your answers.

© 2019 McGraw-Hill Education. All Rights Reserved.

Question 37 of 58

Suppose that the functions f and g are defined as follows.

$$f(x) = \frac{1}{2x^2+1}$$
$$g(x) = \sqrt{5x+3}$$

Find $f+g$ and $f \cdot g$. Then, give their domains using interval notation.

$(f+g)(x) =$	
Domain of $f+g$:	
$(f \cdot g)(x) =$	
Domain of $f \cdot g$:	

Question 38 of 58

Suppose that the functions u and w are defined as follows.

$$u(x) = -2x - 2$$
$$w(x) = x^2 + 1$$

Find the following.

$$(w \circ u)(-3)$$
$$(u \circ w)(-3)$$

© 2019 McGraw-Hill Education. All Rights Reserved.

Question 39 of 58

Suppose that the functions f and g are defined as follows.

$$f(x) = \frac{6}{x},\ x \neq 0$$
$$g(x) = x^2 - 7$$

Find the compositions $f \circ f$ and $g \circ g$.

Simplify your answers as much as possible.
(Assume that your expressions are defined for all x in the domain of the composition. You do *not* have to indicate the domain.)

$(f \circ f)(x) =$ _____
$(g \circ g)(x) =$ _____

Question 40 of 58

For the real-valued functions $f(x) = \sqrt{3x+21}$ and $g(x) = x - 2$, find the composition $f \circ g$ and specify its domain using interval notation.

$(f \circ g)(x) =$

Domain of $f \circ g$:

Question 41 of 58

The surface area $S(r)$ (in square meters) of a spherical balloon with radius r meters is given by $S(r) = 4\pi r^2$.

The radius $P(t)$ (in meters) after t seconds is given by $P(t) = \frac{4}{3}t$.

Write a formula for the surface area $N(t)$ (in square meters) of the balloon after t seconds.

It is not necessary to simplify.

$N(t) =$

© 2019 McGraw-Hill Education. All Rights Reserved.

Question 42 of 58

Suppose that y varies directly with x, and $y = 10$ when $x = 25$.

(a) Write a direct variation equation that relates x and y.
Equation:
(b) Find y when $x = 6$.
$y =$

Question 43 of 58

For a moving object, the force acting on the object varies directly with the object's acceleration. When a force of $24\ \mathrm{N}$ acts on a certain object, the acceleration of the object is $4\ \mathrm{m/s^2}$. If the force is changed to $18\ \mathrm{N}$, what will be the acceleration of the object?

© 2019 McGraw-Hill Education. All Rights Reserved.

Question 44

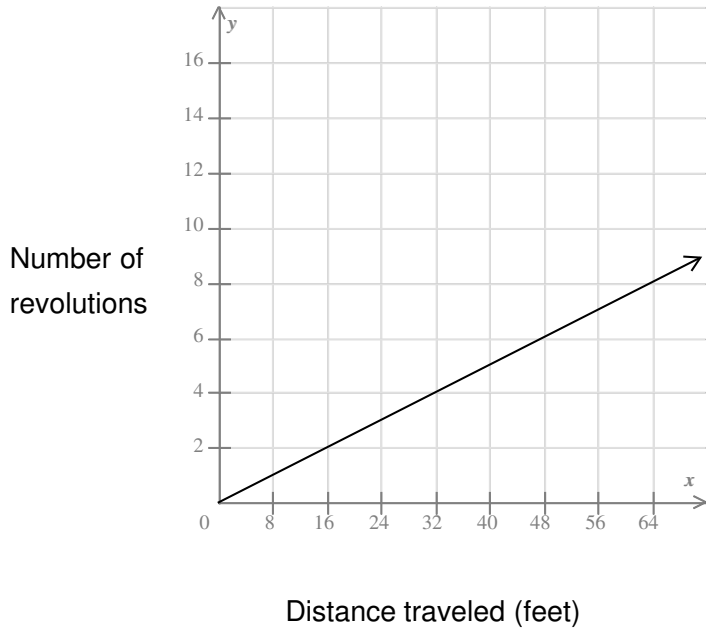

of 58

Karen is riding her bike. The number of revolutions (turns) her wheels make varies directly with the distance she travels. See the graph below.

(a) How far does Karen travel per revolution?

feet

(b) What is the slope of the graph?

Question 45 of 58

Suppose that y varies inversely with x, and $y = 4$ when $x = 3$.

(a) Write an inverse variation equation that relates x and y.
Equation:
(b) Find y when $x = 16$.
$y =$

© 2019 McGraw-Hill Education. All Rights Reserved.

Question 46 of 58

When a constant force acts upon an object, the acceleration of the object varies inversely with its mass. When a certain constant force acts upon an object with mass $4\ \text{kg}$, the acceleration of the object is $13\ \text{m/s}^2$. If the same force acts upon another object whose mass is $26\ \text{kg}$, what is this object's acceleration?

Question 47 of 58

Write an equation that expresses the following relationship.

w varies directly with the cube of u and inversely with d

In your equation, use k as the constant of proportionality.

Question 48 of 58

The volume V of a fixed amount of a gas varies directly as the temperature T and inversely as the pressure P. Suppose that $V = 160\ \text{cm}^3$ when $T = 320$ kelvin and $P = 12\ \frac{\text{kg}}{\text{cm}^2}$. Find the temperature when $V = 90\ \text{cm}^3$ and $P = 16\ \frac{\text{kg}}{\text{cm}^2}$.

$\square$ kelvin

© 2019 McGraw-Hill Education. All Rights Reserved.

Question 49

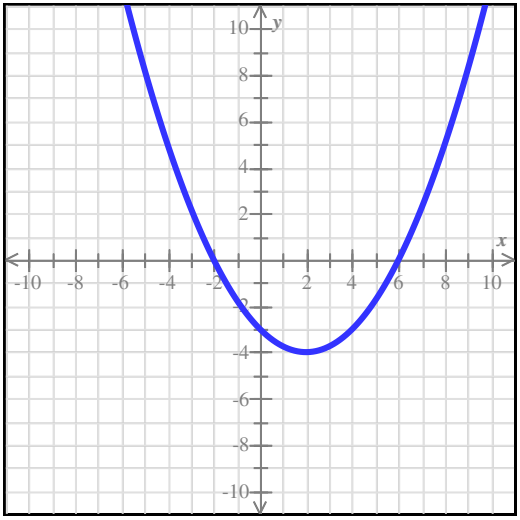

of 58

Use the graph of the parabola to fill in the table.

(a) Does the parabola open upward or downward?

upward downward

(b) Find the coordinates of the vertex.

vertex: (,)

(c) Find the equation of the axis of symmetry.

equation of axis of symmetry:

(d) Find the intercept(s).

For both the x- and y-intercept(s), make sure to do the following.

- If there is more than one, separate them with commas.
- If there are none, select "None".

x-intercept(s):

y-intercept(s):

© 2019 McGraw-Hill Education. All Rights Reserved.

Question 50

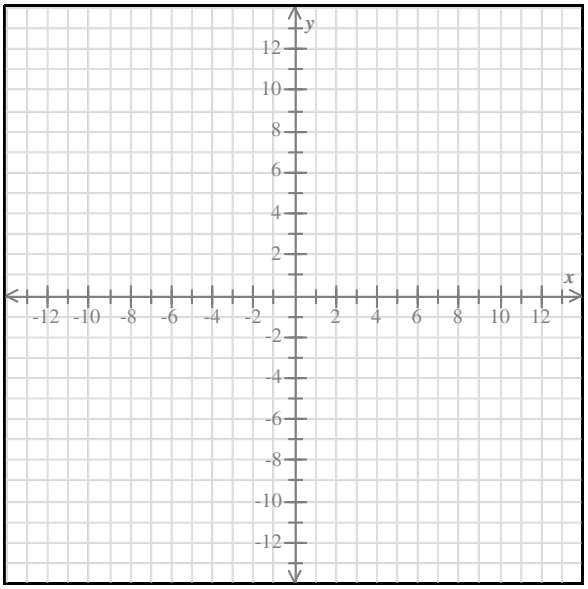

Graph the parabola.

$$y = x^2 - 10x + 27$$

of 58

Question 51

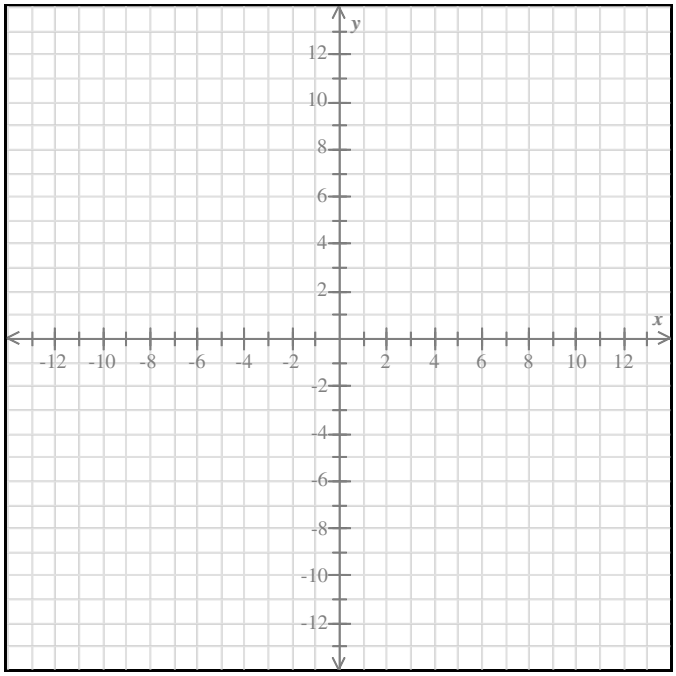

Graph the parabola.

$$y = 2(x-5)^2 - 3$$

of 58

© 2019 McGraw-Hill Education. All Rights Reserved.

Question 52

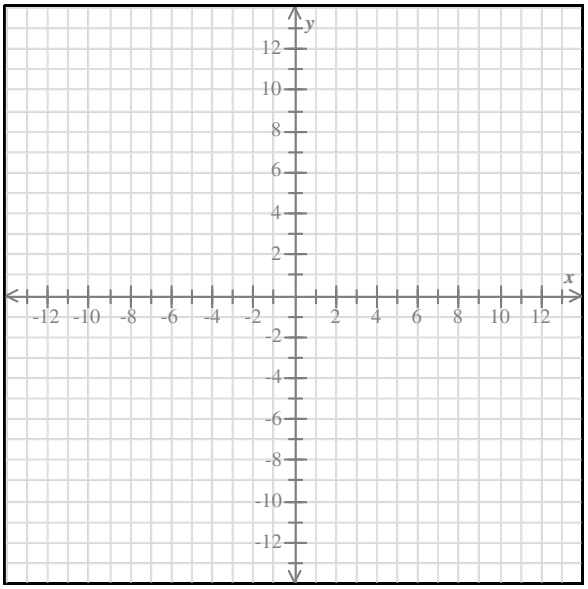

Graph the parabola.

$$y = -2x^2 - 4x + 3$$

of 58

Question 53 of 58

Find the x-intercept(s) and the coordinates of the vertex for the parabola $y = x^2 - 2x - 35$. If there is more than one x-intercept, separate them with commas.

Question 54 of 58

Answer the questions below about the quadratic function.

$$g(x) = 3x^2 - 6x + 6$$

Does the function have a minimum or maximum value?
Where does the minimum or maximum value occur? $x =$
What is the function's minimum or maximum value?

© 2019 McGraw-Hill Education. All Rights Reserved.

Question 55 of 58

A ball is thrown vertically upward. After t seconds, its height h (in feet) is given by the function $h(t) = 48t - 16t^2$. What is the maximum height that the ball will reach?

Do not round your answer.

Question 56

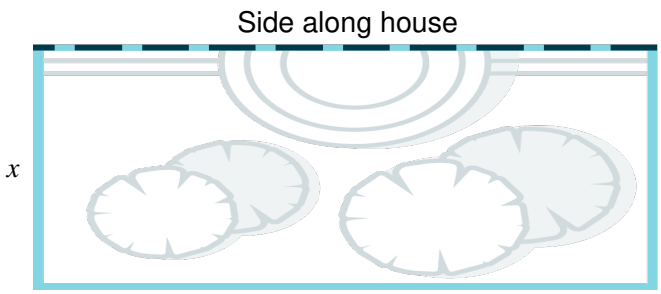

of 58

Kevin has 480 meters of fencing. He will use it to form three sides of a rectangular garden. The fourth side will be along a house and will not need fencing.

As shown below, one of the sides has length x (in meters).

(a) Find a function that gives the area $A(x)$ of the garden (in square meters) in terms of x.

$A(x) = \square$

(b) What side length x gives the maximum area that the garden can have?

Side length x : $\square$ meters

(c) What is the maximum area that the garden can have?

Maximum area: $\square$ square meters

© 2019 McGraw-Hill Education. All Rights Reserved.

Question 57

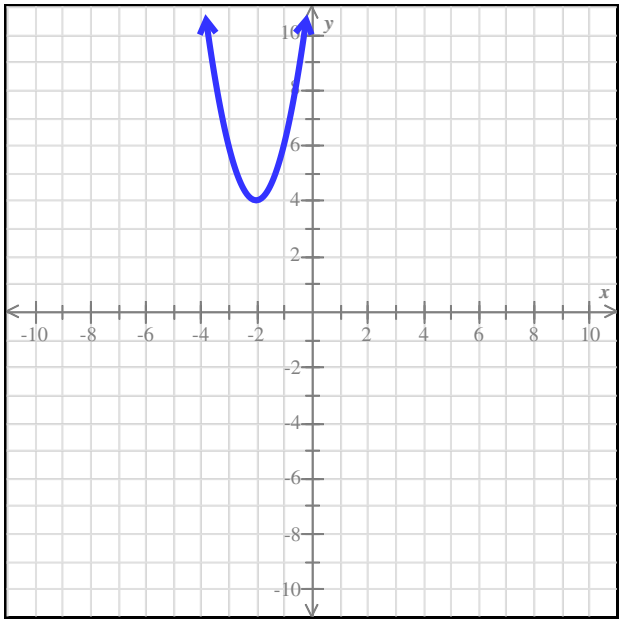

of 58

The graph of a quadratic function with vertex $(-2, 4)$ is shown in the figure below.
Find the domain and the range.

Write the domain and range using interval notation.

domain = _____

range = _____

Question 58

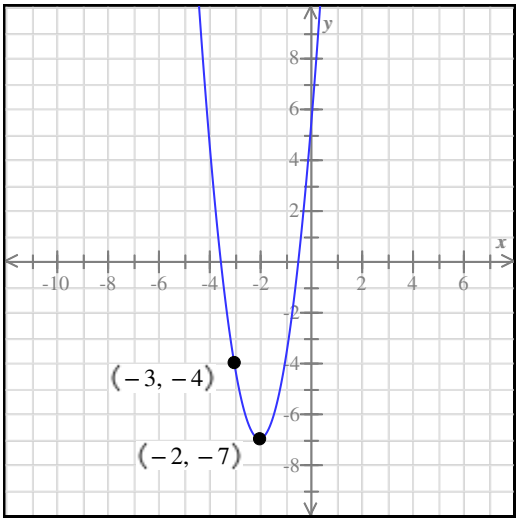

of 58

Find the equation of the quadratic function f whose graph is shown below.

© 2019 McGraw-Hill Education. All Rights Reserved.

Practice Problems for Exam 3 Version #2 Answers for class Lacoste College Algebra Fall 2019

Question 1 of 58

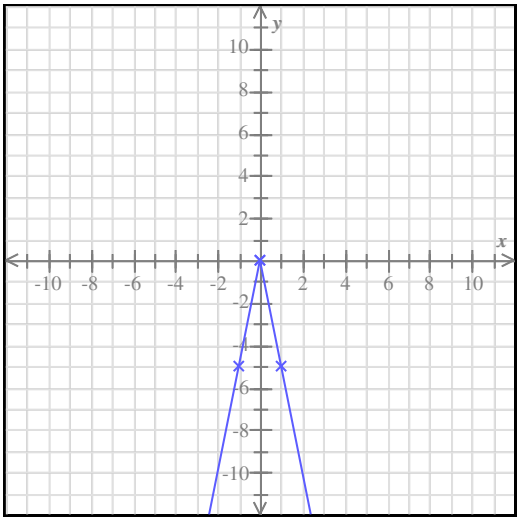

Question 2 of 58

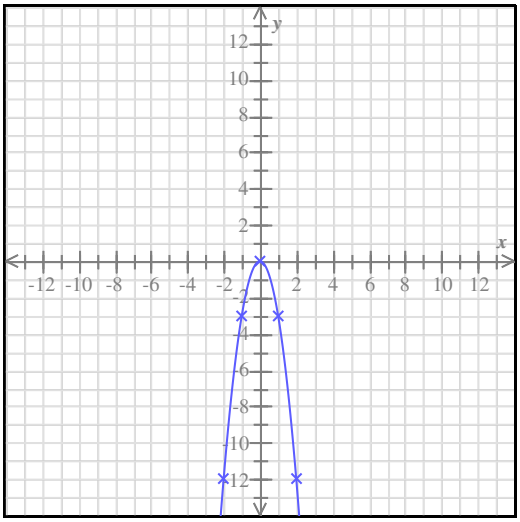

Question 3

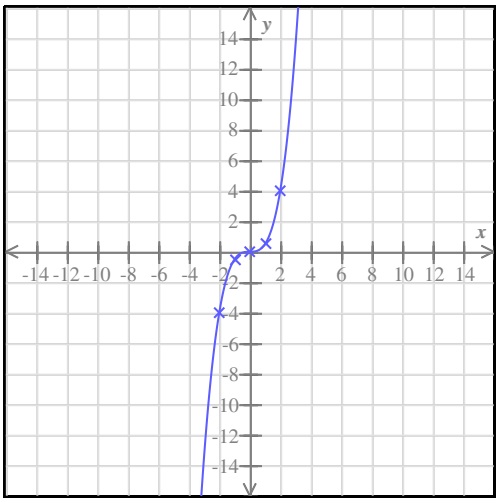

of 58

© 2019 McGraw-Hill Education. All Rights Reserved.

Question 4 of 58

$$f(27) = 4$$

$$f(-125) = -4$$

Question 5 of 58

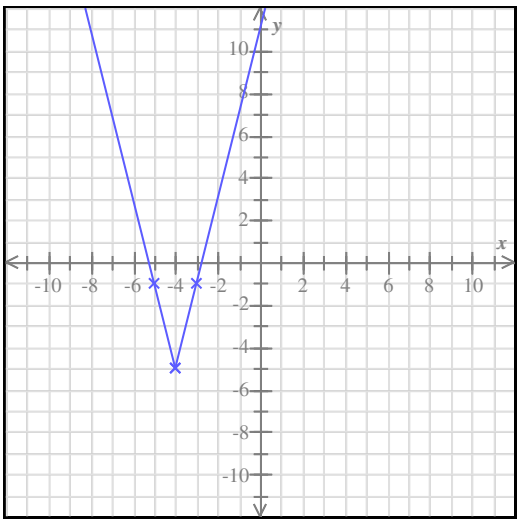

Question 6 of 58

© 2019 McGraw-Hill Education. All Rights Reserved.

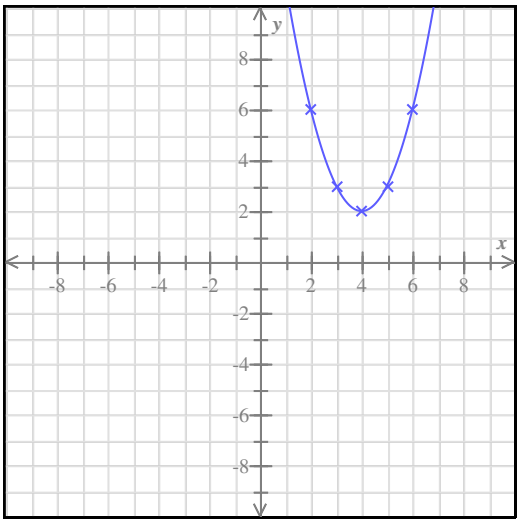

Question 7 of 58

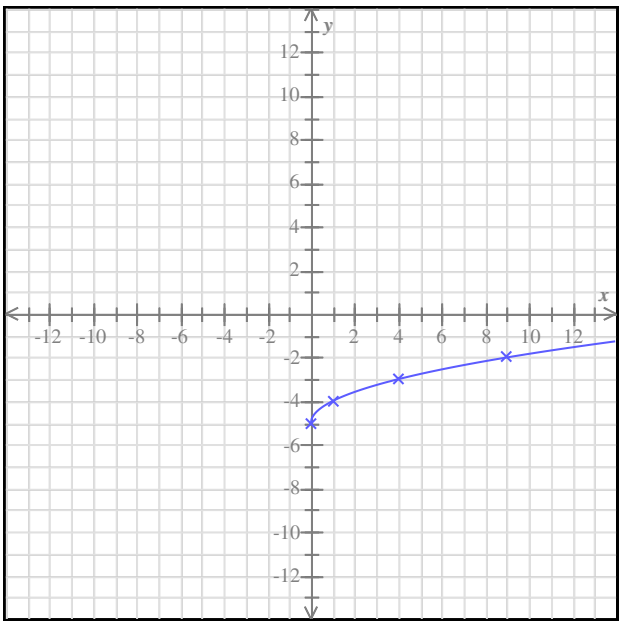

Question 8 of 58

© 2019 McGraw-Hill Education. All Rights Reserved.

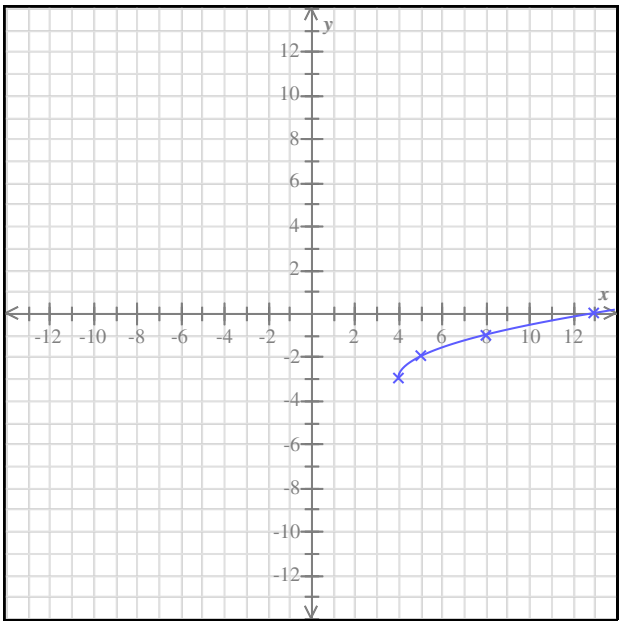

Question 9 of 58

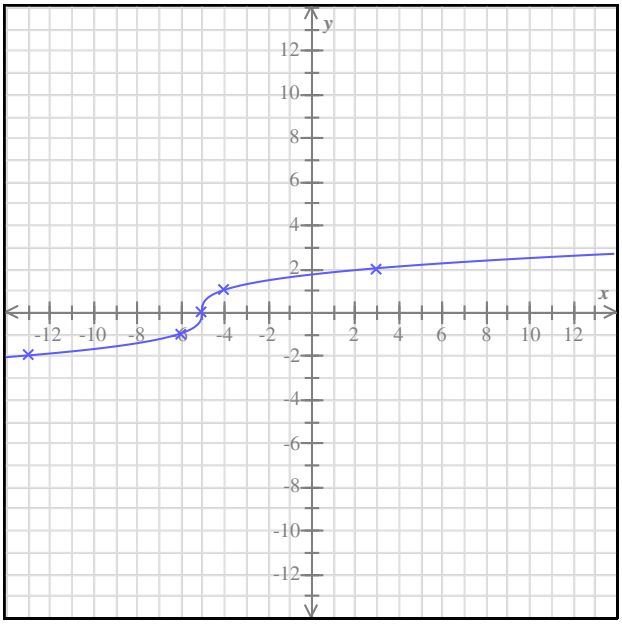

Question 10 of 58

© 2019 McGraw-Hill Education. All Rights Reserved.

(a)

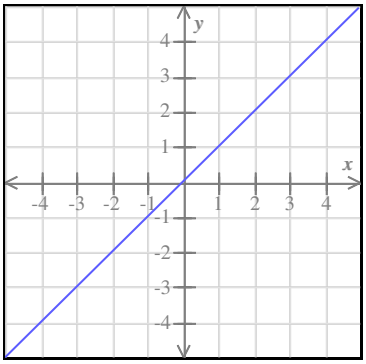

$f(x) = x$

(b)

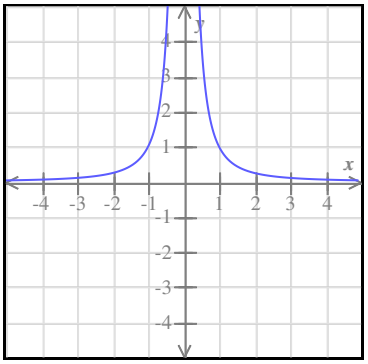

$f(x) = \frac{1}{x^2}$

(c)

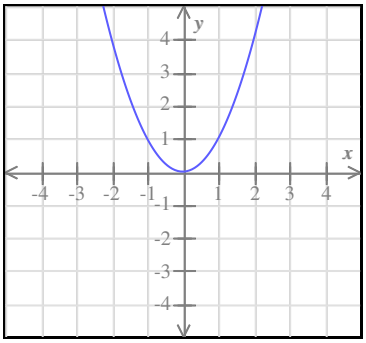

$f(x) = x^2$

(d)

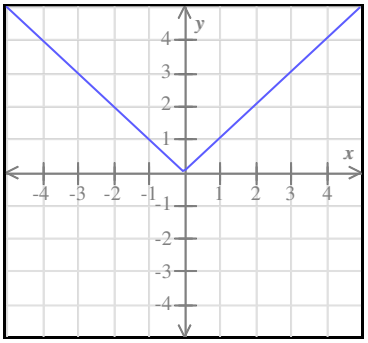

$f(x) = |x|$

Question 11 of 58

Part (a)

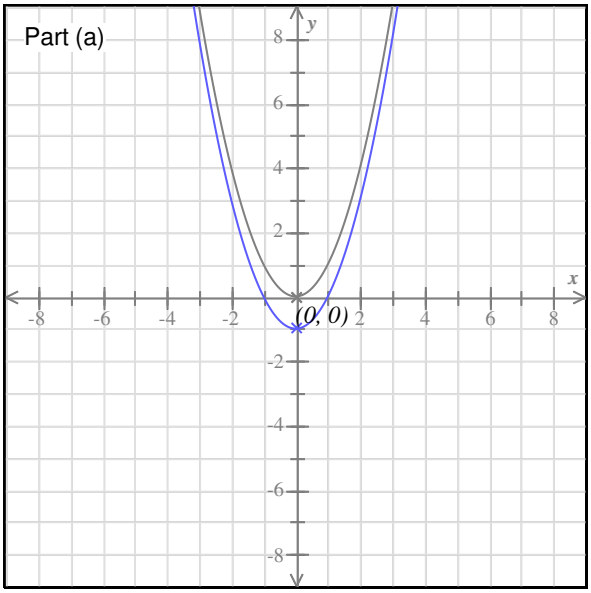

Part (b)

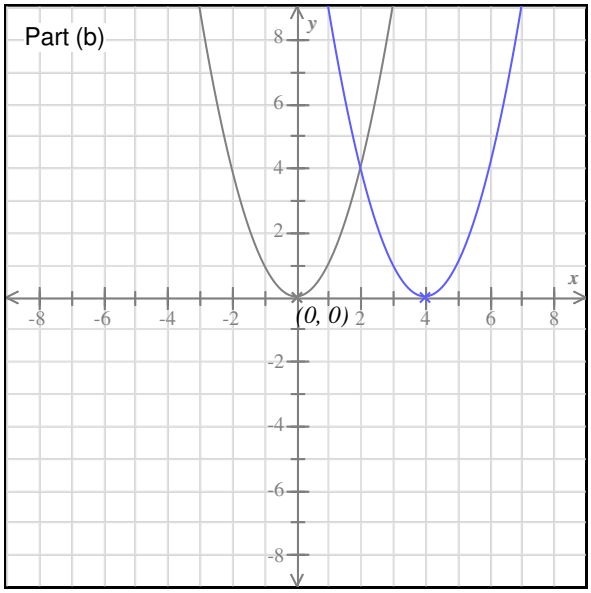

Question 12 of 58

© 2019 McGraw-Hill Education. All Rights Reserved.

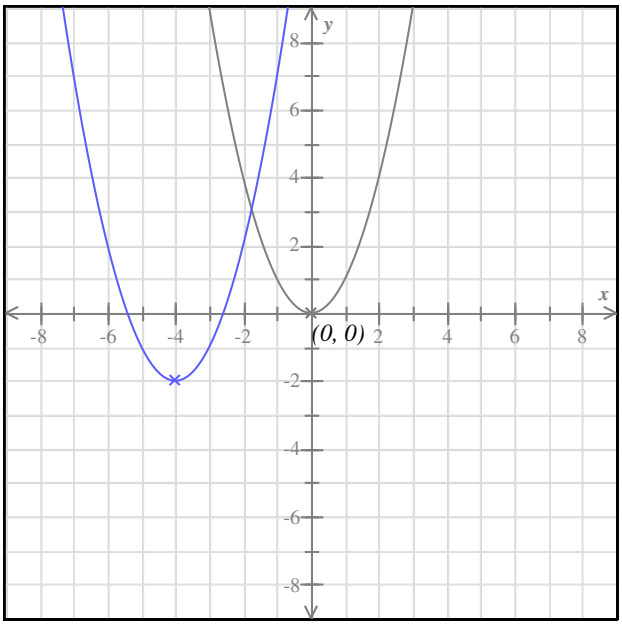

Question 13 of 58

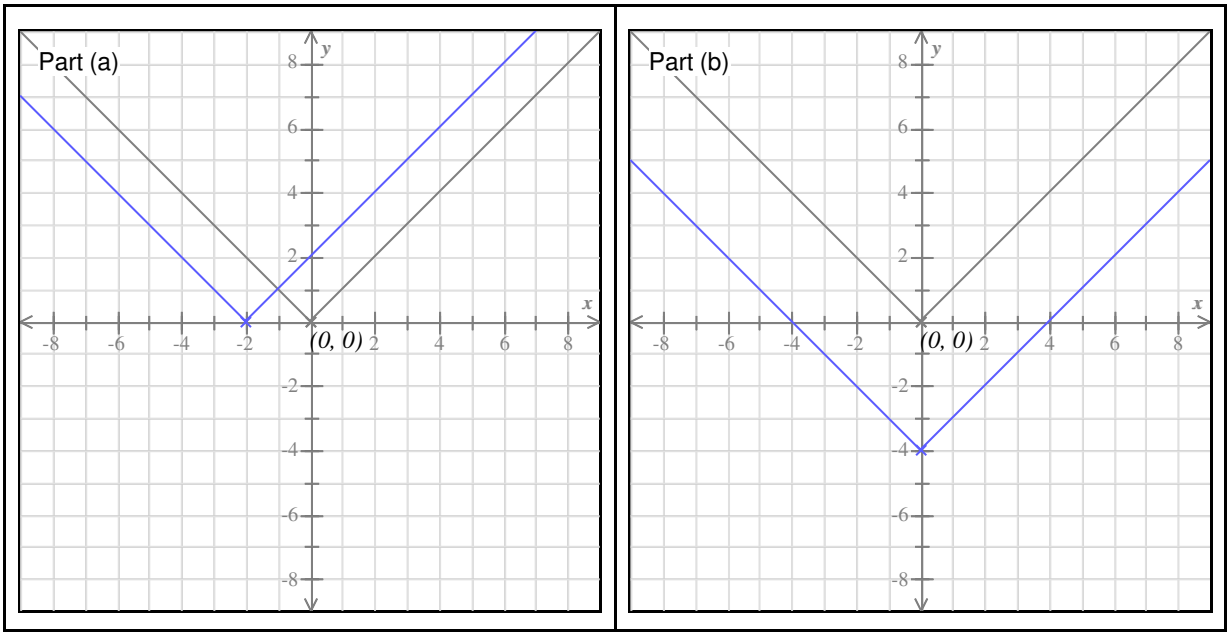

Question 14 of 58

© 2019 McGraw-Hill Education. All Rights Reserved.

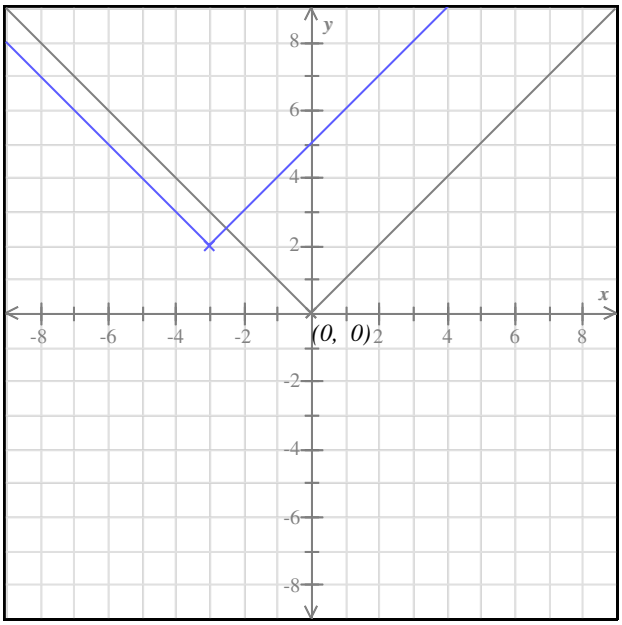

Question 15 of 58

	A	B	C	D
(a) For each coefficient, choose whether it is positive or negative	Positive	Negative	Negative	Positive
(b) Choose the coefficient closest to 0	◉	○	○	○
(c) Choose the coefficient with the greatest value	○	○	○	◉

Question 16 of 58

$$f(x) = 2x^2 - 7$$

Question 17

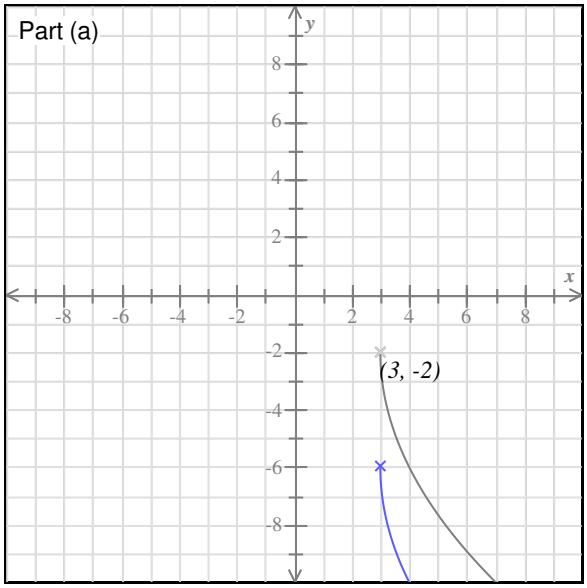

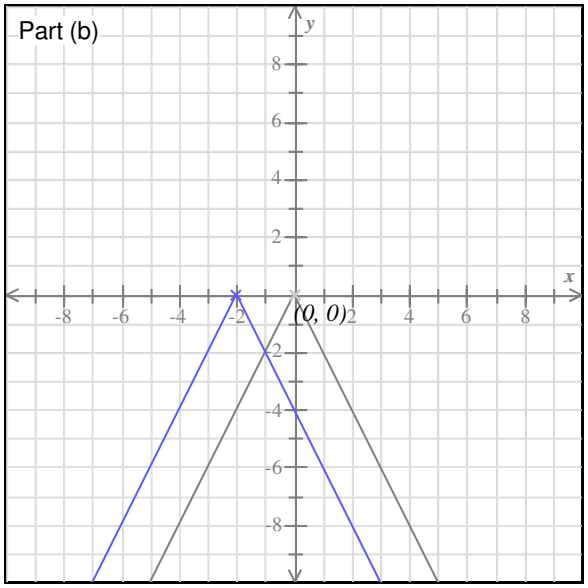

of 58

© 2019 McGraw-Hill Education. All Rights Reserved.

Question 18 of 58

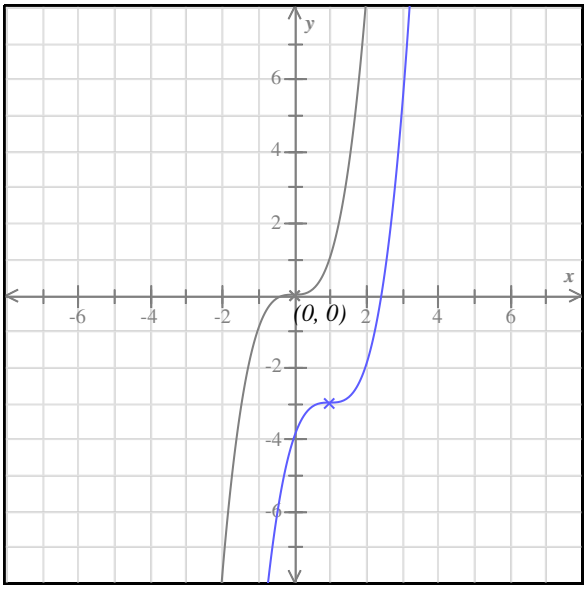

Question 19 of 58

© 2019 McGraw-Hill Education. All Rights Reserved.

The graph of $y = f(x)$ is shown. Graph $y = \frac{1}{2}f(x)$.

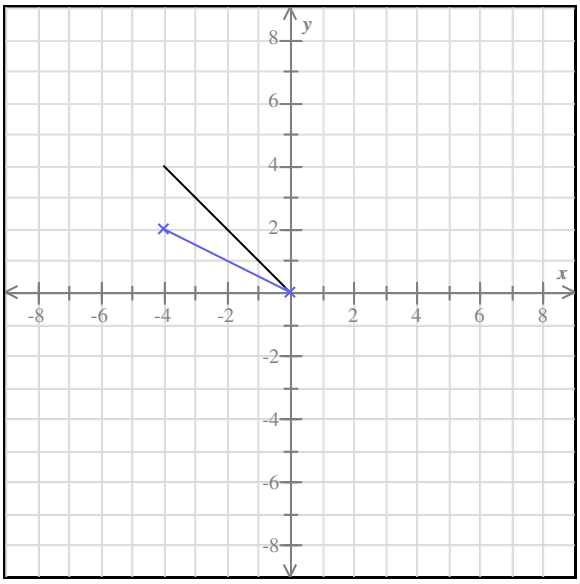

The graph of $y = g(x)$ is shown. Graph $y = g\left(\frac{1}{2}x\right)$.

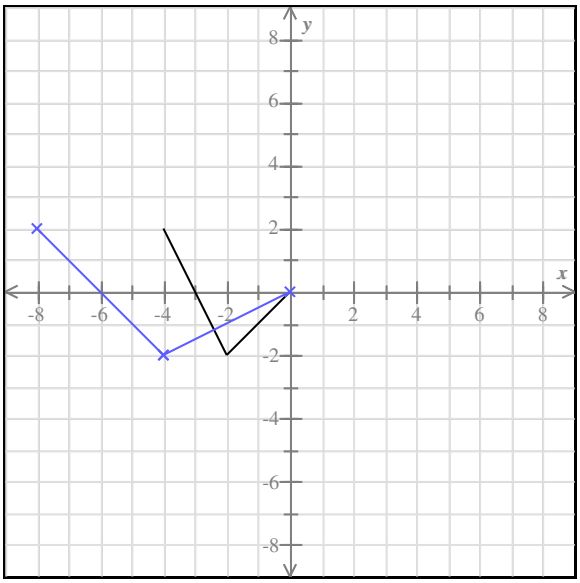

Question 20 of 58

© 2019 McGraw-Hill Education. All Rights Reserved.

The graph of $y = h(x)$ is shown. Draw the graph of $y = h(2x) + 1$.

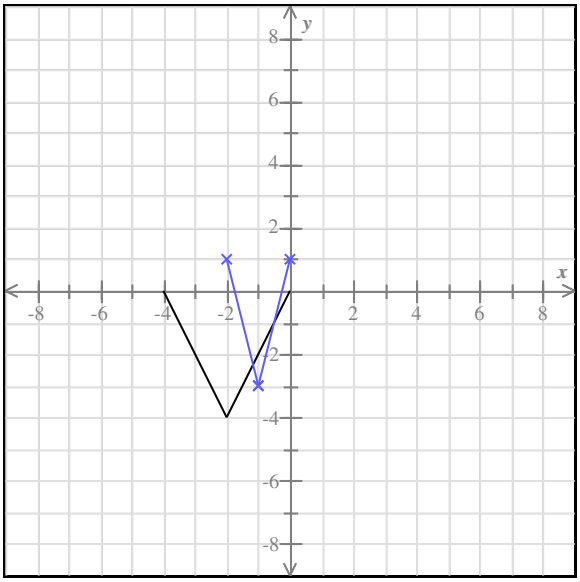

The graph of $y = g(x)$ is shown. Draw the graph of $y = -g(x) - 3$.

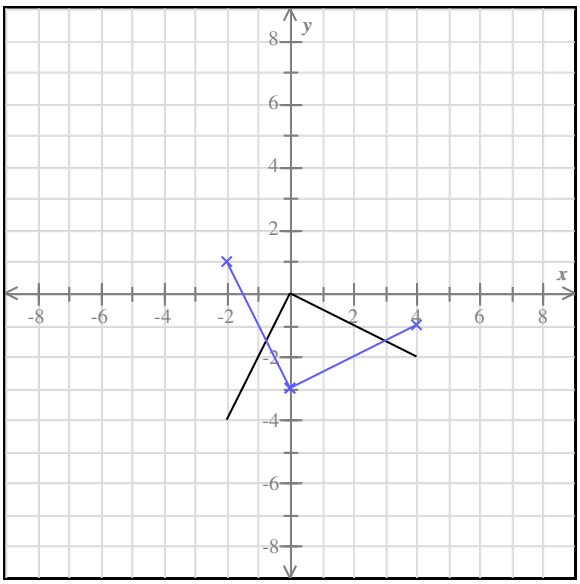

Question 21

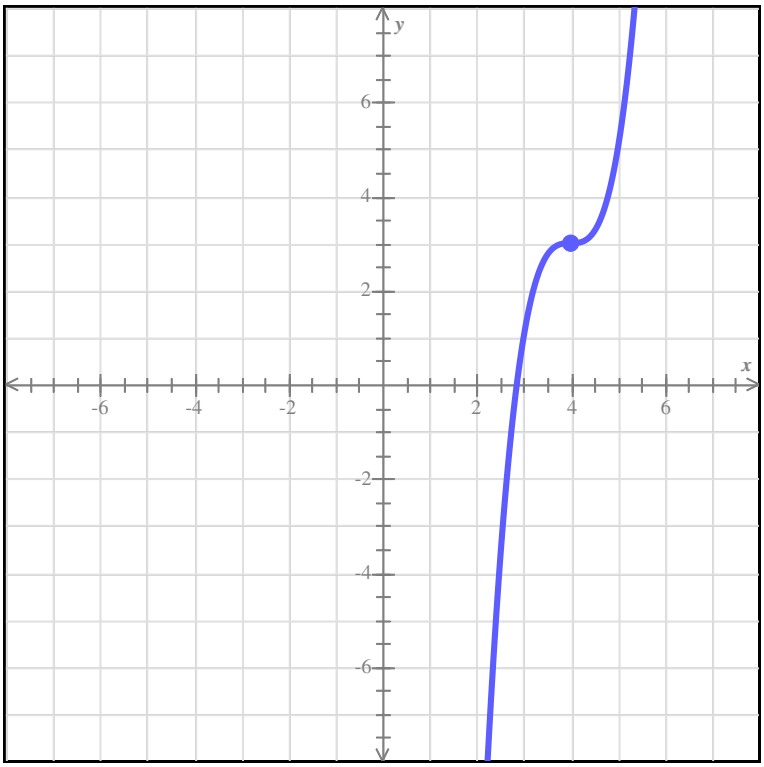

of 58

© 2019 McGraw-Hill Education. All Rights Reserved.

Question 22 of 58

$$h(x) = \sqrt{x-3} + 4$$

Question 23 of 58

(a)

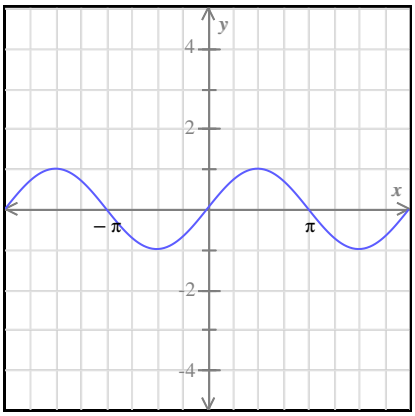

Symmetry:

- [ ] x-axis
- [ ] y-axis
- [x] origin
- [ ] none of these

(b)

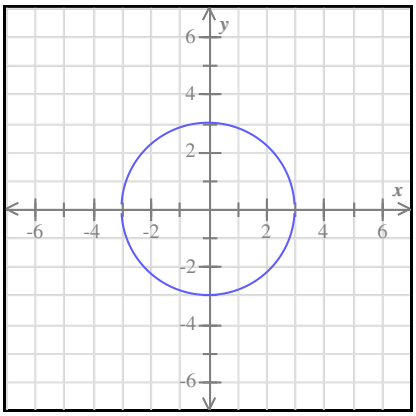

Symmetry:

- [x] x-axis
- [x] y-axis
- [x] origin
- [ ] none of these

(c)

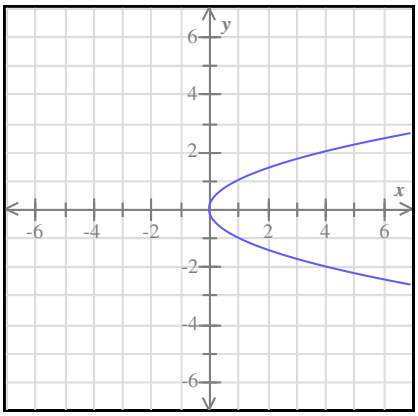

Symmetry:

- [x] x-axis
- [ ] y-axis
- [ ] origin
- [ ] none of these

© 2019 McGraw-Hill Education. All Rights Reserved.

Question 24 of 58

$y = 1 - x^4$	$25x^4 + 6y^4 = 90$
Symmetry:	Symmetry:
☐ x-axis ☑ y-axis ☐ origin ☐ none of the above	☑ x-axis ☑ y-axis ☑ origin ☐ none of the above

Question 25 of 58

$g(0) = 1$
$g(1) = 4$
$g(2) = 3$

Question 26 of 58

$(0, 2), (6, 7)$

Question 27 of 58

(a) All local minimum values of f: -3 , -5

(b) All values at which f has a local minimum: -2 , 4

Question 28 of 58

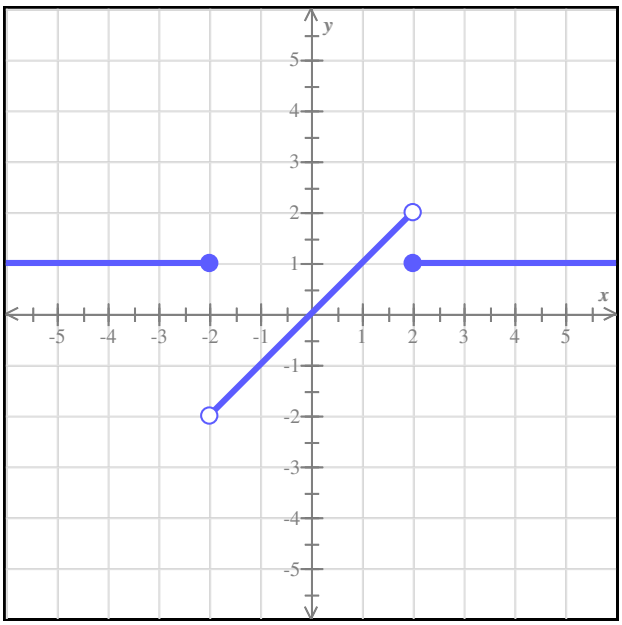

© 2019 McGraw-Hill Education. All Rights Reserved.

Question 29 of 58

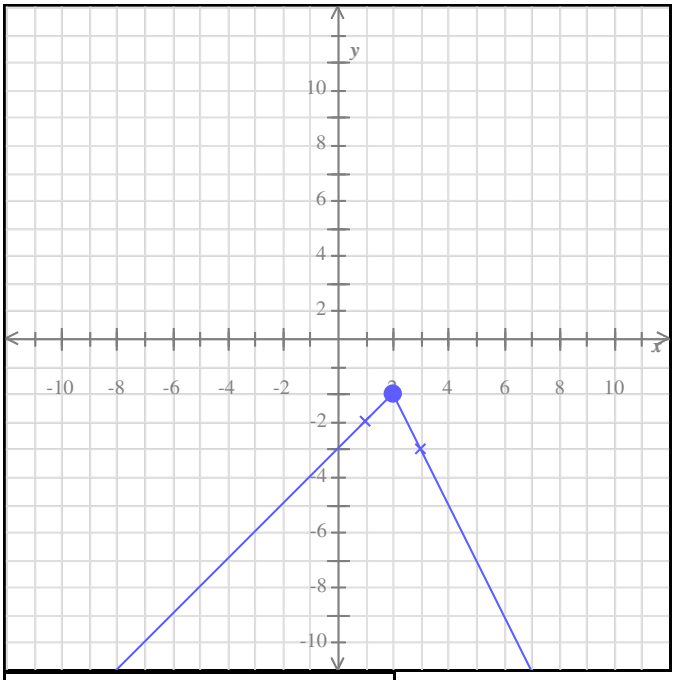

Is the function continuous?

- (●) Yes
- ( ) No

Question 30 of 58

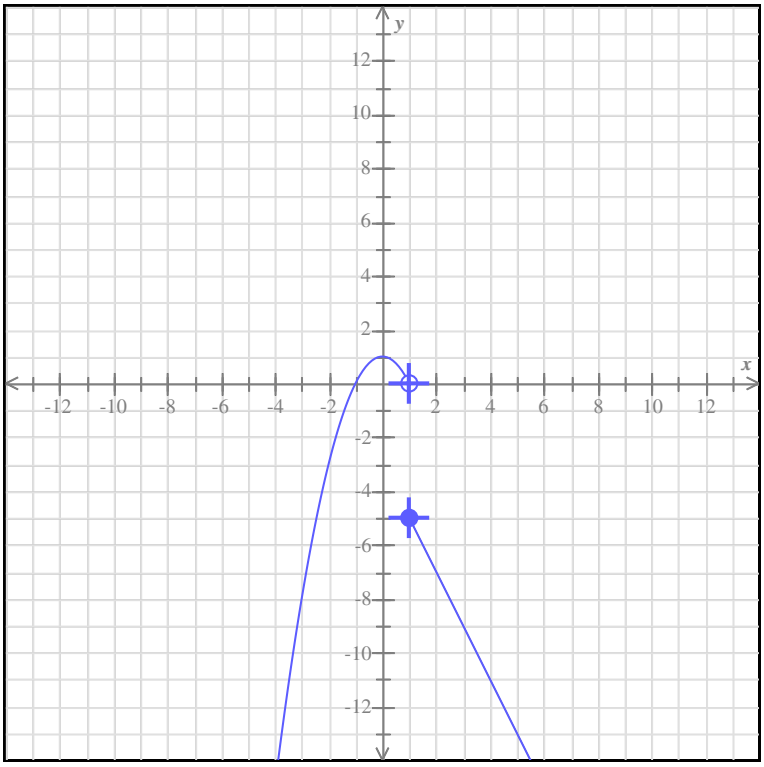

Is the function f continuous? ( ) Yes (●) No

© 2019 McGraw-Hill Education. All Rights Reserved.

Question 31 of 58

The function r	The function s
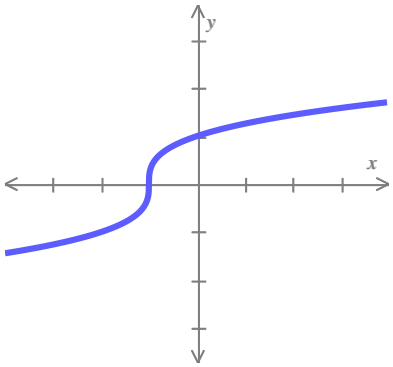 ○ Even ○ Odd ◉ Neither	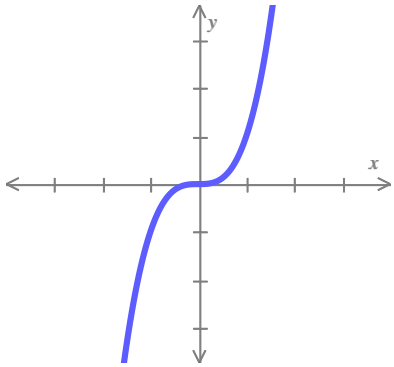 ○ Even ◉ Odd ○ Neither
$g(x) = 5x^2$ ◉ Even ○ Odd ○ Neither	$h(x) = -4x^5 + 3x^3$ ○ Even ◉ Odd ○ Neither

Question 32 of 58

$f(x)=\sqrt{3x^2+1}$	$g(x)=x^2\lvert x\rvert+7$	$h(x)=\dfrac{1}{x+5}$
◉ Even	◉ Even	○ Even
○ Odd	○ Odd	○ Odd
○ Neither	○ Neither	◉ Neither

Question 33 of 58

$$C=20.65+0.85M$$

Question 34 of 58

$$(f+g)(x)=4x^2+x+5$$
$$(f\cdot g)(x)=4x^3+20x^2$$
$$(f-g)(2)=-9$$

Question 35 of 58

© 2019 McGraw-Hill Education. All Rights Reserved.

(a) $\left(\frac{g}{h}\right)(-4)=\frac{25}{44}$

(b) Value(s) that are NOT in the domain of $\frac{g}{h}$: $\frac{8}{9}$

Question 36 of 58

$$\left(\frac{f}{g}\right)(x)=\frac{x-5}{x}$$

Domain of $\frac{f}{g}$: $(-\infty,\ -4)\cup(-4,\ 0)\cup(0,\ \infty)$

Question 37 of 58

$(f+g)(x)=\frac{1}{2x^2+1}+\sqrt{5x+3}$ Domain of $f+g$: $\left[-\frac{3}{5},\ \infty\right)$
$(f\cdot g)(x)=\frac{\sqrt{5x+3}}{2x^2+1}$ Domain of $f\cdot g$: $\left[-\frac{3}{5},\ \infty\right)$

Question 38 of 58

$(w\circ u)(-3)=17$
$(u\circ w)(-3)=-22$

Question 39 of 58

$(f\circ f)(x)=x$
$(g\circ g)(x)=x^4-14x^2+42$

© 2019 McGraw-Hill Education. All Rights Reserved.

Question 40 of 58

$(f \circ g)(x) = \sqrt{3x+15}$

Domain of $f \circ g$: $[-5, \infty)$

Question 41 of 58

$N(t) = 4\pi\left(\frac{4}{3}t\right)^2$

Question 42 of 58

(a) Write a direct variation equation that relates x and y.
Equation: $y = \frac{2}{5}x$
(b) Find y when $x = 6$.
$y = \frac{12}{5}$

Question 43 of 58

3 m/s^2

Question 44 of 58

(a) How far does Karen travel per revolution?

8 feet

(b) What is the slope of the graph?

$\frac{1}{8}$

Question 45 of 58

© 2019 McGraw-Hill Education. All Rights Reserved.

(a) Write an inverse variation equation that relates x and y.
Equation: $y = \frac{12}{x}$
(b) Find y when $x = 16$.
$y = \frac{3}{4}$

Question 46 of 58

2 m/s^2

Question 47 of 58

$w = \frac{k u^3}{d}$

Question 48 of 58

The temperature is 240 kelvin.

Question 49 of 58

© 2019 McGraw-Hill Education. All Rights Reserved.

(a) Does the parabola open upward or downward?

- (•) upward
- ( ) downward

(b) Find the coordinates of the vertex.

vertex: $(2, -4)$

(c) Find the equation of the axis of symmetry.

equation of axis of symmetry: $x = 2$

(d) Find the intercept(s).

For both the x- and y-intercept(s), make sure to do the following.

- If there is more than one, separate them with commas.
- If there are none, select "None".

x-intercept(s): $-2, 6$

y-intercept(s): -3

Question 50 of 58

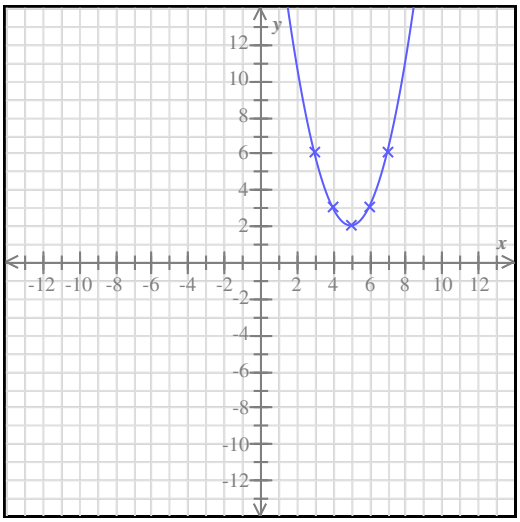

© 2019 McGraw-Hill Education. All Rights Reserved.

Question 51 of 58

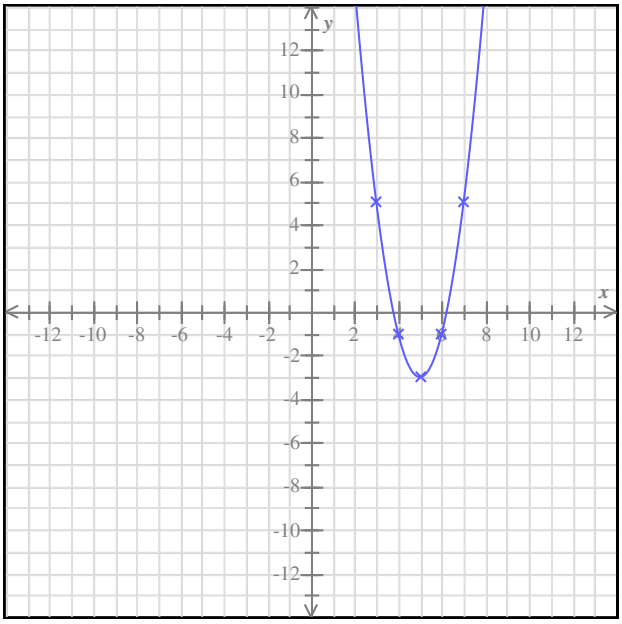

Question 52 of 58

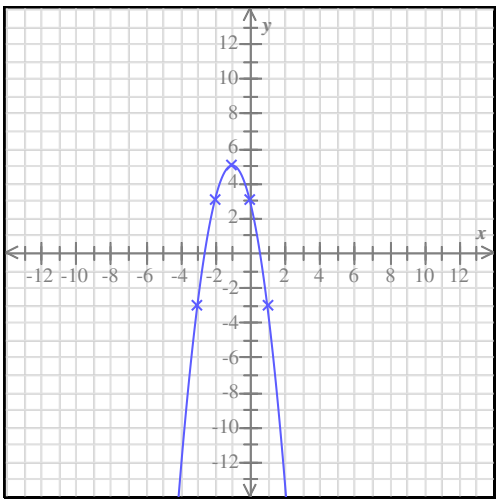

Question 53 of 58

x-intercept(s): -5 , 7

vertex: $(1, -36)$

Question 54 of 58

© 2019 McGraw-Hill Education. All Rights Reserved.

Does the function have a minimum or maximum value?

- (•) Minimum
- ( ) Maximum

Where does the minimum or maximum value occur?

$x = 1$

What is the function's minimum or maximum value?

3

© 2019 McGraw-Hill Education. All Rights Reserved.

Question 55 of 58

Height: 36 feet

Question 56 of 58

(a) Find a function that gives the area $A(x)$ of the garden (in square meters) in terms of x. $A(x) = 480x - 2x^2$
(b) What side length x gives the maximum area that the garden can have? Side length x : 120 meters
(c) What is the maximum area that the garden can have? Maximum area: $28{,}800$ square meters

Question 57 of 58

domain: $(-\infty, \infty)$

range: $[4, \infty)$

Question 58 of 58

$f(x) = 3(x+2)^2 - 7$

© 2019 McGraw-Hill Education. All Rights Reserved.